1.

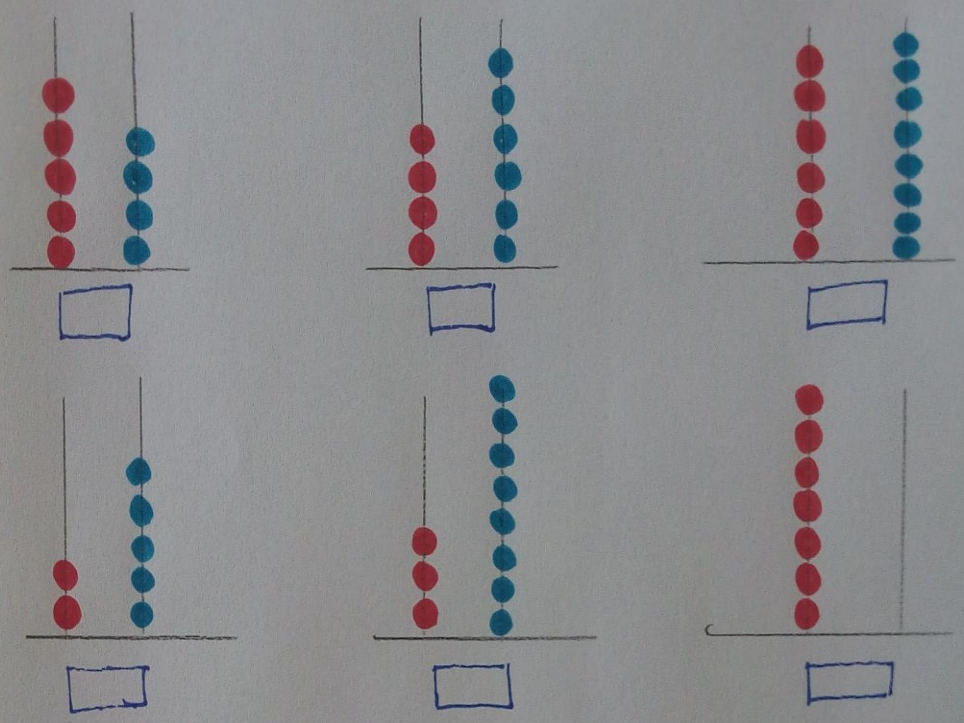

Γράφω ποιον αριθμό βλέπω στον άβακα:

2.

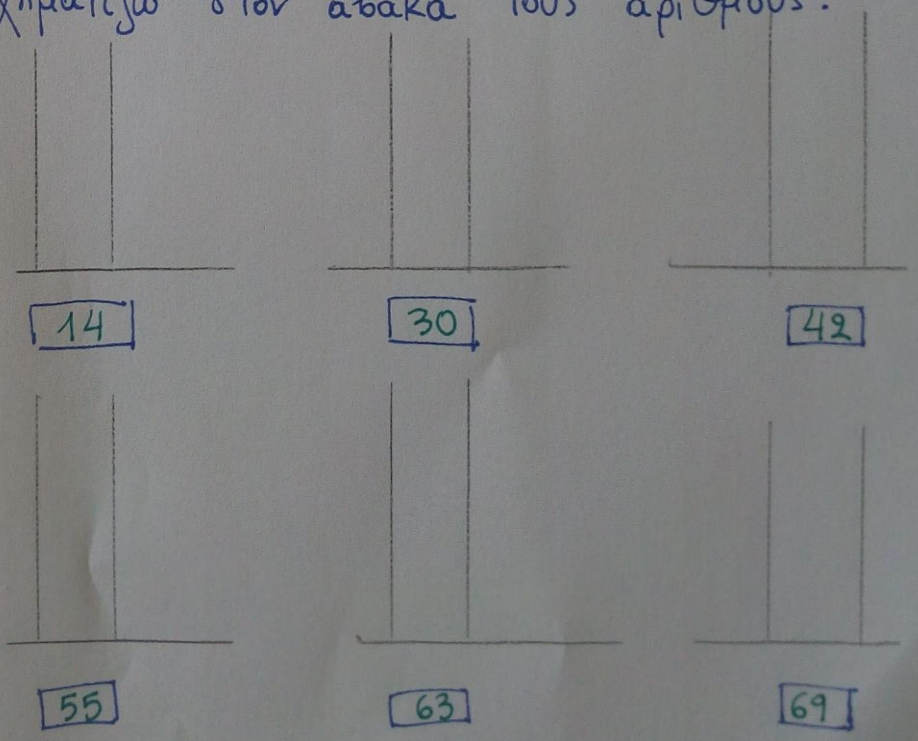

Σχηματίζω στον άβακα τους αριθμούς: